CFG palier 1 module 3 Géométrie

Exercices cours 3 : *Figures planes* *Correction*

Correction 1.

En utilisant le papier pointé ci-dessous, tracer les figures demandées.

Un triangle	Un quadrilatère régulier	Un polygone à 5 côtés
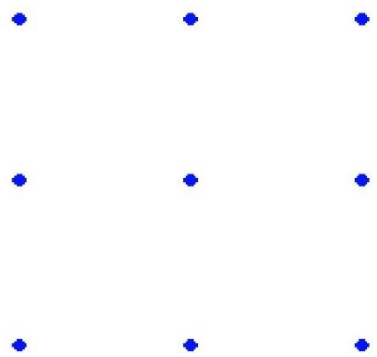	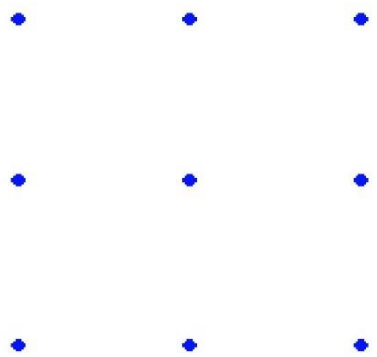	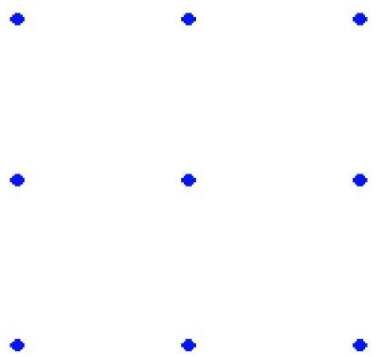

Correction 2.

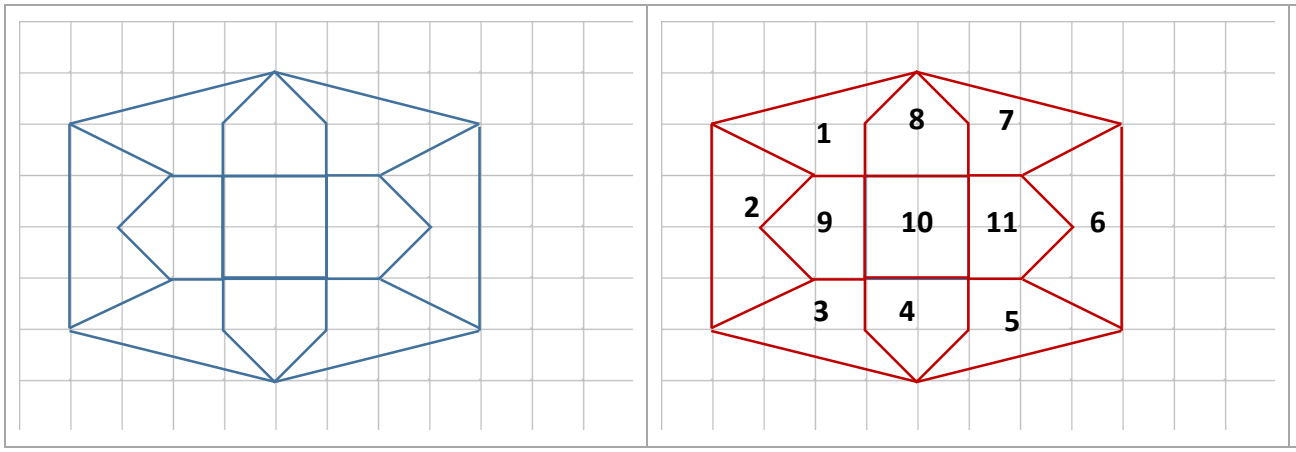

En utilisant le papier quadrillé ci-dessous, reproduire la figure.

Combien de polygones sont nécessaires pour former cette figure ?.**11**.

 Copyleft 1992–2021

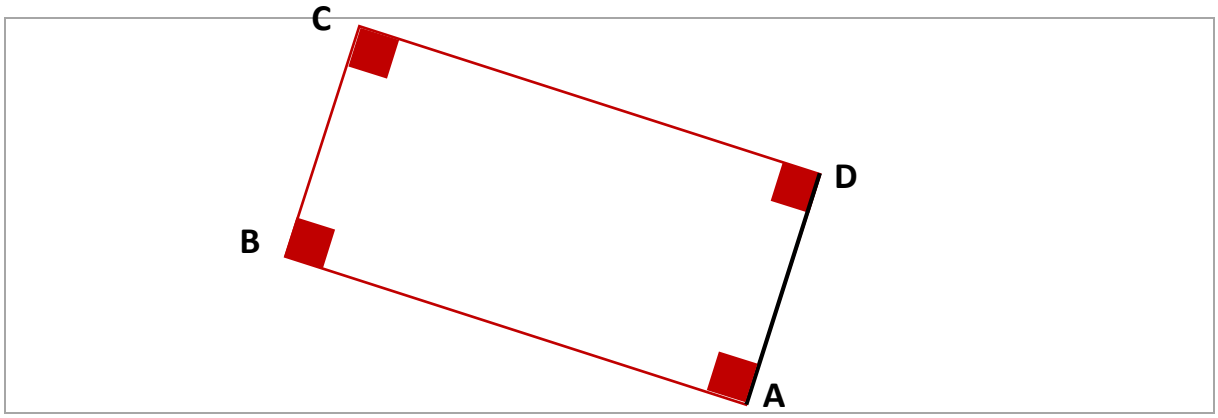

Correction 3.

A partir du côté AD= 3 cm déjà tracé, construire un rectangle de longueur AB = 6 cm

Exercice 4.

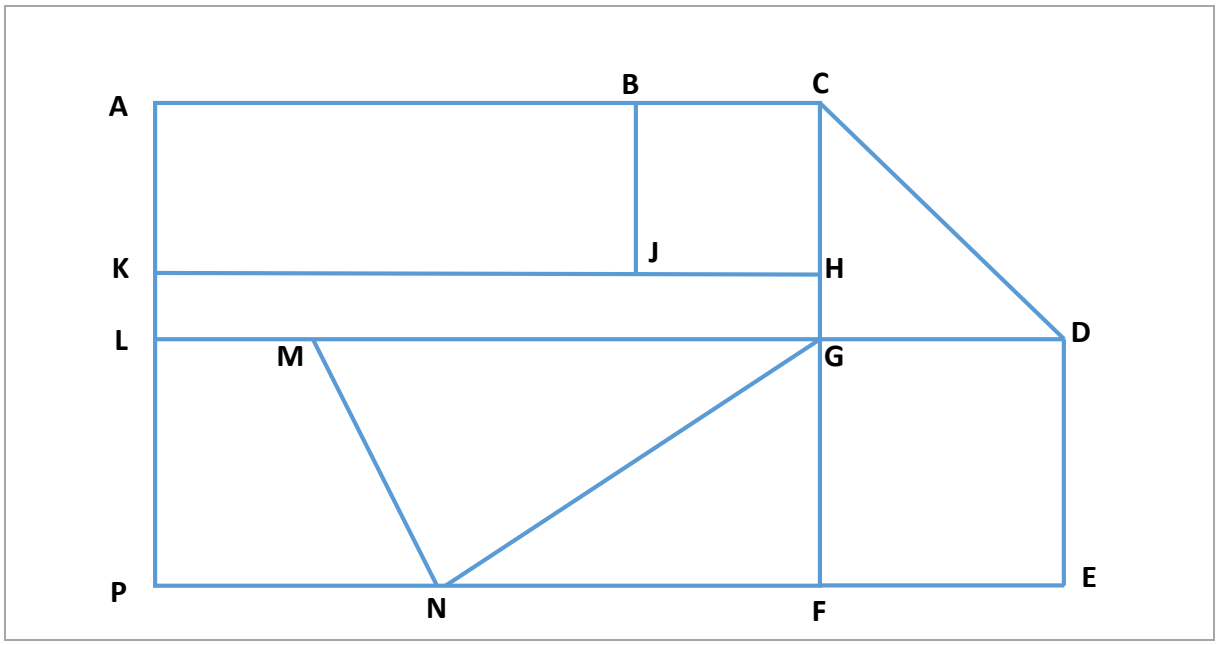

D'après la figure ci-dessus, nommer :

- 2 carrés : BCHJ ; KHGL ; DEFG
- 2 rectangles : ABJK ; LGFP ; LDEP ; ACHK ;KHGL ; LDEP
- 2 triangles : CGD ; GMN, GFN
- 1 triangle rectangle : GMN ou GNF
- 1 quadrilatère qui soit ni un carré ni un rectangle : LMNP ou MGFN

Correction 5.

Compter les faces de chaque solide.

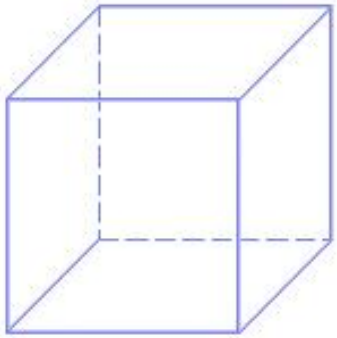	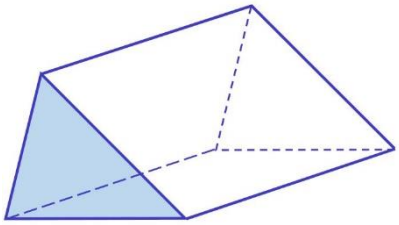	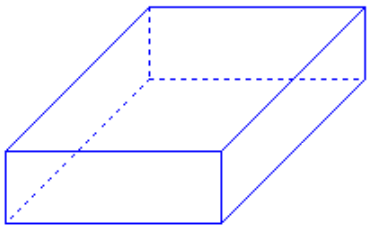
……6….faces	……5….faces	……6….faces

Correction 6.

Compter les arêtes de chaque solide.

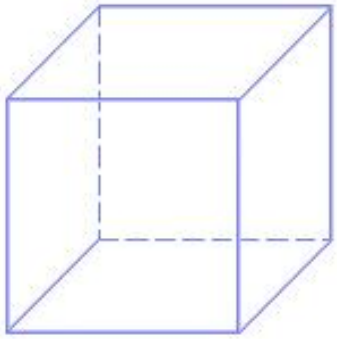	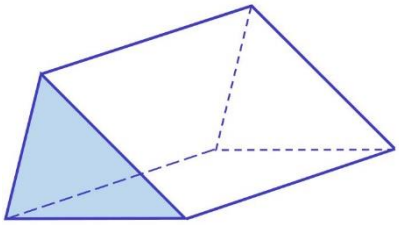	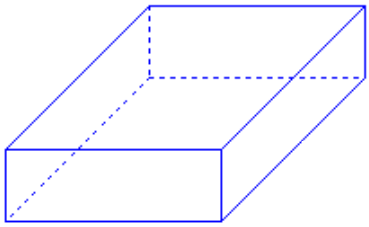
…12…….arêtes	……7…. arêtes	……12…. arêtes

Correction 7.

Cocher la bonne réponse.

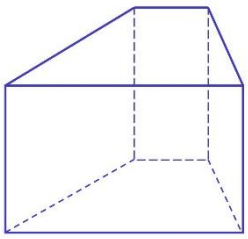 ☐ cube ☐ pavé ☒ autre	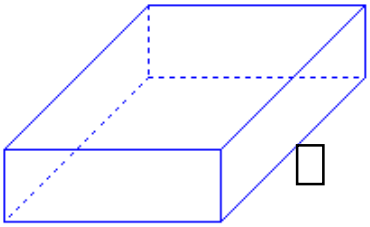 ☐ cube ☒ pavé ☐ autre	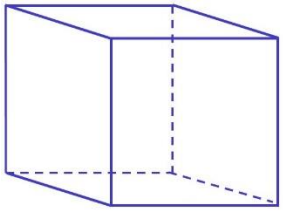 ☒ cube ☐ pavé ☐ autre
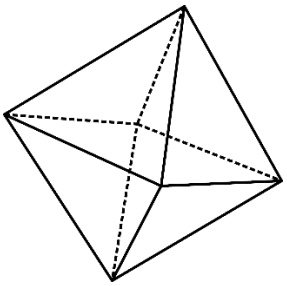 ☐ cube ☐ pavé ☒ autre	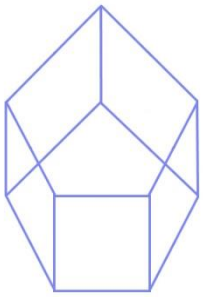 ☐ cube ☐ pavé ☒ autre	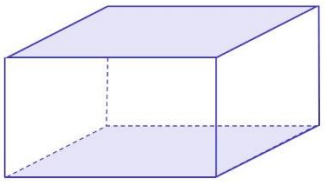 ☐ cube ☒ pavé ☐ autre
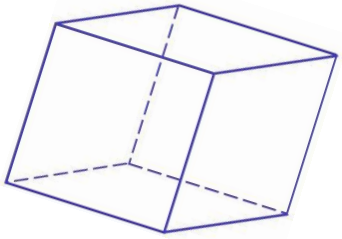 ☒ cube ☐ pavé ☐ autre	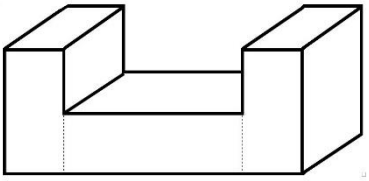 ☐ cube ☐ pavé ☒ autre	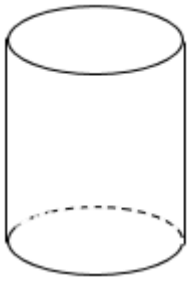 ☐ cube ☐ pavé ☒ autre

 Copyleft 1992–2021